Shapes Tally Chart

A tally mark is a line to help you count.

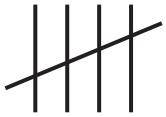

Five tally marks look like this:

Shape	Draw what you saw	Tally what you saw
Circle		
Oval		
Triangle		
Square		
Rectangle		

When you're done, count up the tally marks: _____

Which shape did you find the most of? _____

Which shape did you find the fewest of? _____

Did you find any other shapes? _____

© 2021 GSUSA. All rights reserved. Not for commercial use. This material is proprietary to GSUSA and may be used, reproduced, distributed exclusively by GSUSA staff, councils, Girl Scout volunteers, service units and/or troops solely in connection with Girl Scouting.